TurtleDiary.com
Re-Imagination of learning

Name: _____

Time: _____ : _____ - _____ : _____ Date: _____

Looking Into Space Part 2

Choose the correct answer.

1. Which planet is the farthest from the Sun?

○ 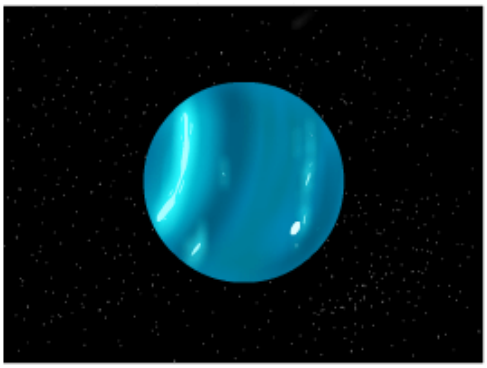

Uranus

○ 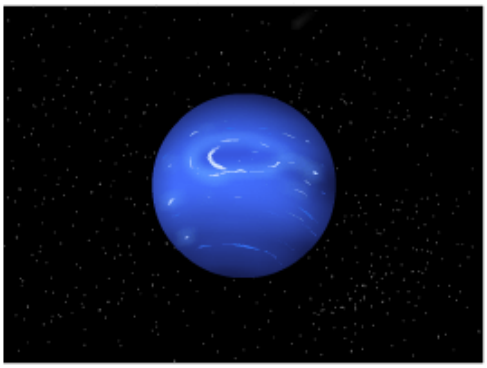

Neptune

2. What is the name of the planet with the most rings around it?

○ 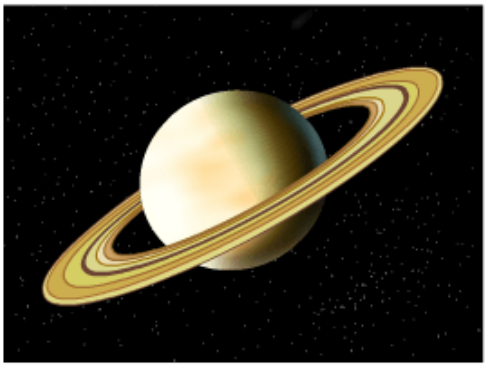

Saturn

○ 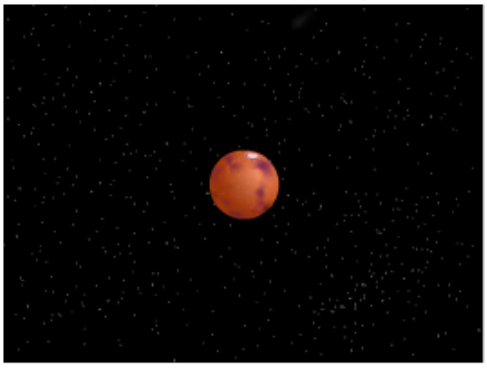

Mars

Copyright © Turtlediary.com. All rights reserved www.turtlediary.com

3. Which of the following is the largest planet in the Solar System?

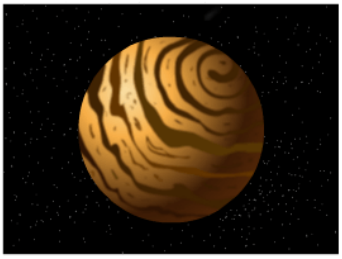

Jupiter

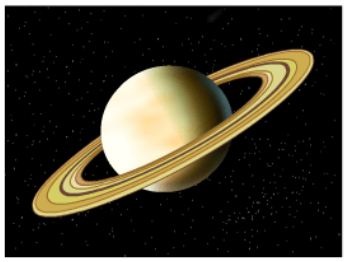

Saturn

4. Which of the following planet has the most moons?

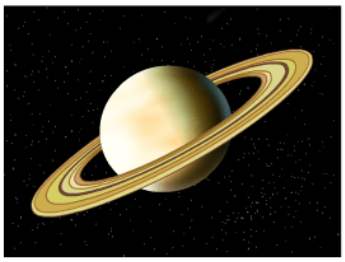

Saturn

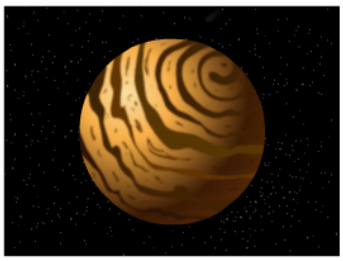

Jupiter

5.

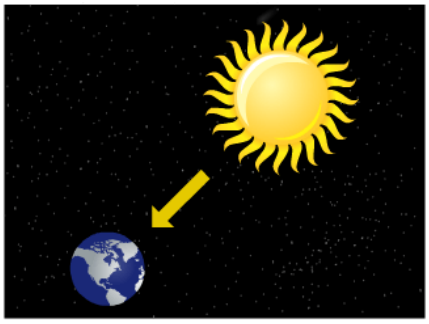

How long does it take light from the Sun to reach the Earth?

about 8 hours

about 8 minutes

TurtleDiary

Copyright © Turtlediary.com. All rights reserved www.turtlediary.com

6. A scientist who uses a view from space to predict the weather is called a _____.

- ◯ meteorologist
- ◯ biologist

7. Which of the following pictures is called a satellite image and used by meteorologists?

◯ 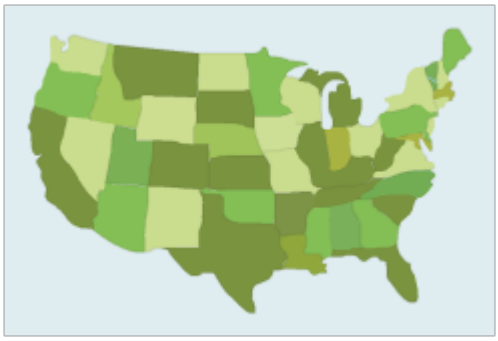

◯ 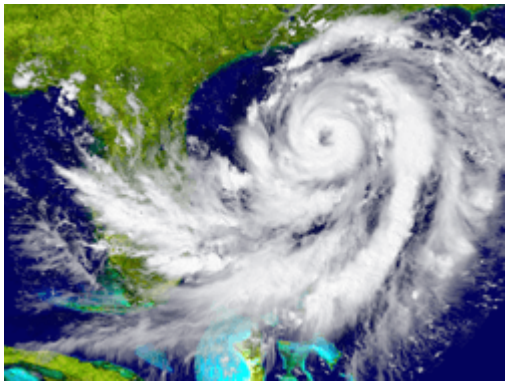

TurtleDiary

Copyright © Turtlediary.com. All rights reserved www.turtlediary.com