TurtleDiary.com
Re-Imagination of learning

Name: _____

Time: _____ : _____ - _____ : _____ Date: _____

Place Value Models - Tens and Ones

Identify the number represented by the given model.

1.

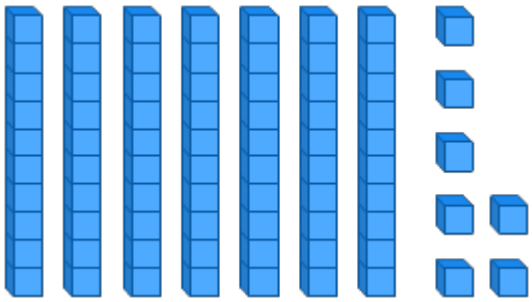

- ◯ 77
- ◯ 67
- ◯ 58
- ◯ 72

2.

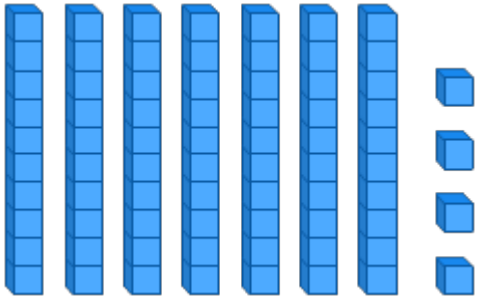

- ◯ 71
- ◯ 75
- ◯ 65
- ◯ 74

Copyright © Turtlediary.com. All rights reserved www.turtlediary.com

3.

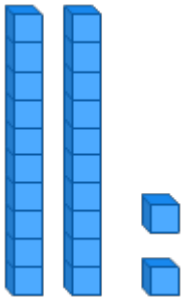

- ◯ 22
- ◯ 23
- ◯ 20
- ◯ 33

4.

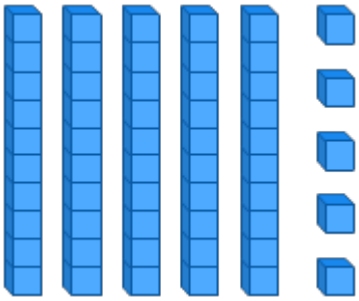

- ◯ 55
- ◯ 52
- ◯ 65
- ◯ 58

5.

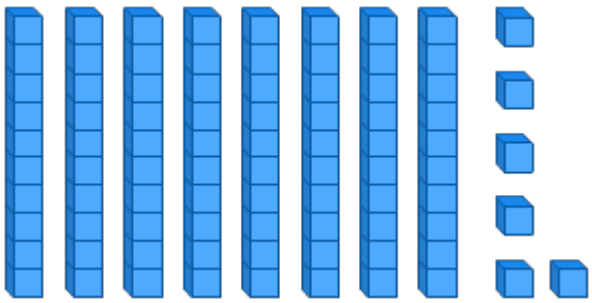

- ◯ 76
- ◯ 86
- ◯ 81
- ◯ 79

TurtleDiary

Copyright © Turtlediary.com. All rights reserved www.turtlediary.com

6.

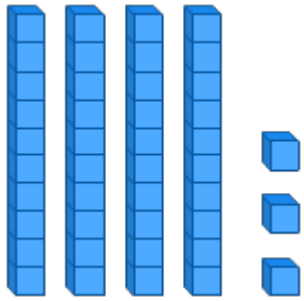

- ◯ 45
- ◯ 43
- ◯ 39
- ◯ 38

7.

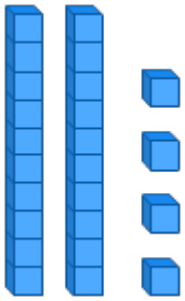

- ◯ 24
- ◯ 22
- ◯ 34
- ◯ 25

8.

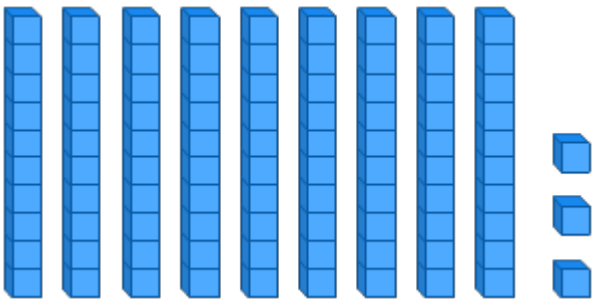

- ◯ 91
- ◯ 94
- ◯ 93
- ◯ 89

TurtleDiary

Copyright © Turtlediary.com. All rights reserved www.turtlediary.com

9.

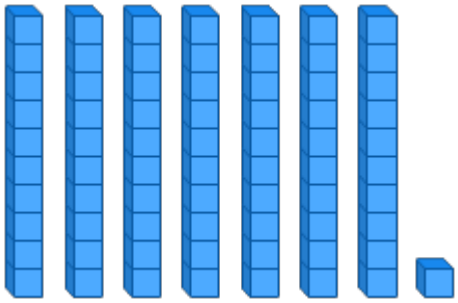

- ◯ 35
- ◯ 71
- ◯ 56
- ◯ 66

10.

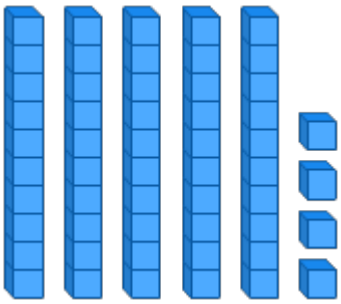

- ◯ 54
- ◯ 36
- ◯ 52
- ◯ 45

Identify the place value model which shows the number 24.

11. ◯

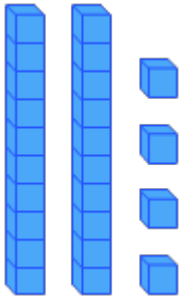

◯

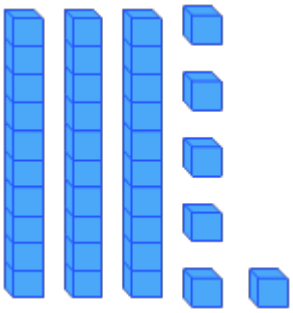

TurtleDiary

Copyright © Turtlediary.com. All rights reserved www.turtlediary.com

Identify the place value model which shows the number 88.

12. ◯ 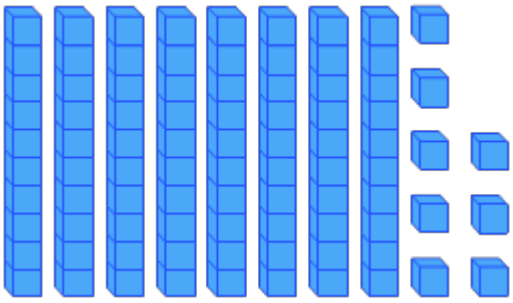 ◯ 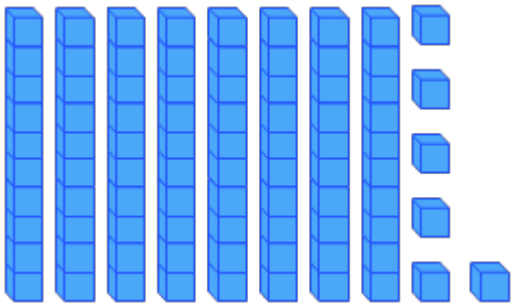

Identify the place value model which shows the number 92.

13. ◯ 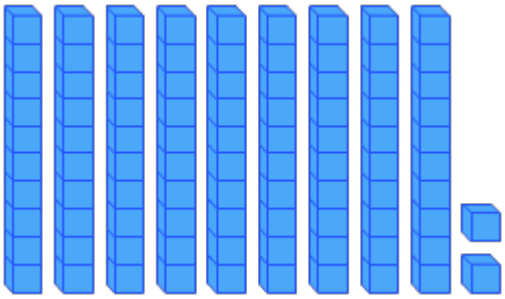 ◯ 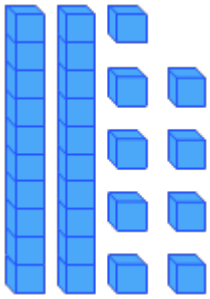

Identify the place value model which shows the number 73.

14. ◯ 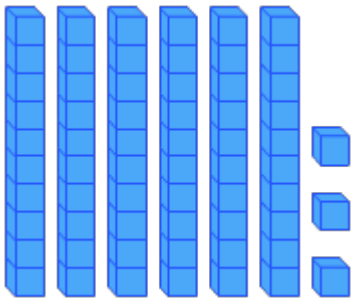 ◯ 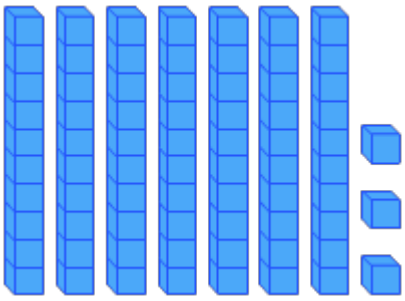

TurtleDiary

Copyright © Turtlediary.com. All rights reserved www.turtlediary.com

Identify the place value model which shows the number 37.

15. ◯ 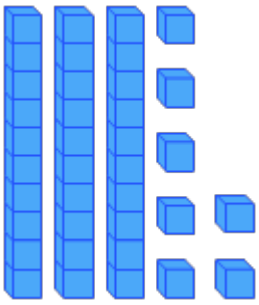 ◯ 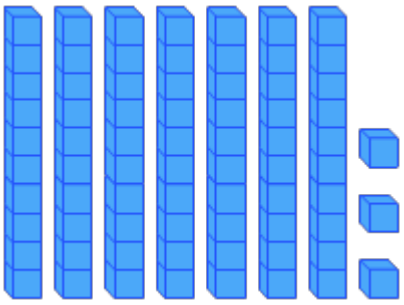

TurtleDiary

Copyright © Turtlediary.com. All rights reserved www.turtlediary.com